Turning and movement

Name:	Class:	Date:

Mark	/ 8	%

1)

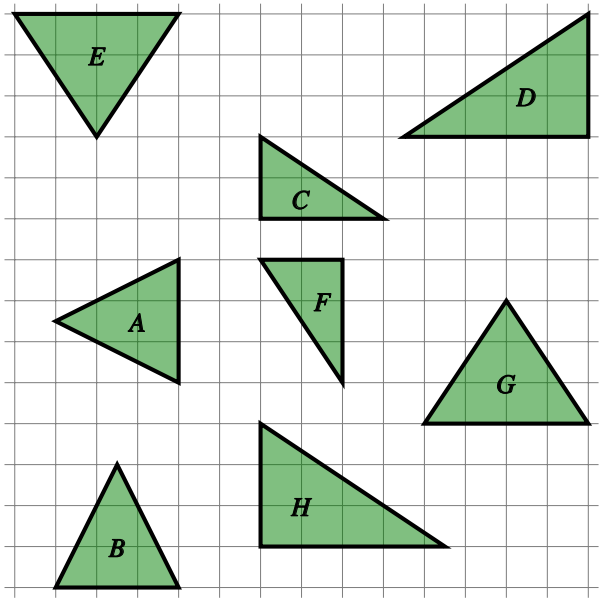

Identify the pairs of congruent shapes in the grid below [1]

B and ____ F and ____

E and ____ D and ____

Copyright Mathster.com 2014. Licensed by Your School with permission to redistribute

2)

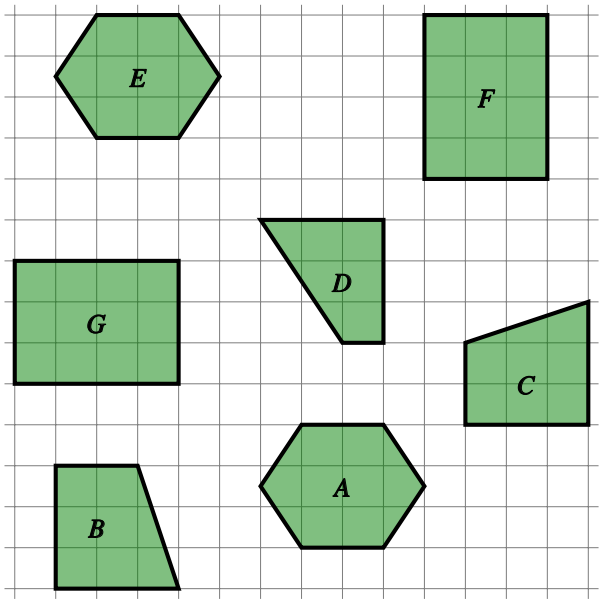

One of the shapes in the grid does not have a matching pair. Which one is it? [1]

Shape = ☐

3) Match the pictures with the words [1]

1.

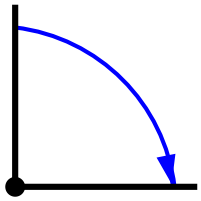

A. three-quarter turn

2.

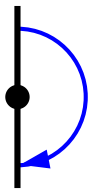

B. half turn

3.

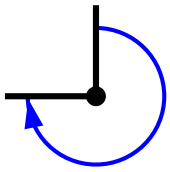

C. full turn

4.

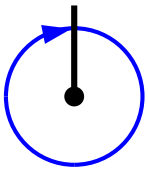

D. quarter turn

Copyright Mathster.com 2014. Licensed by Your School with permission to redistribute

4)

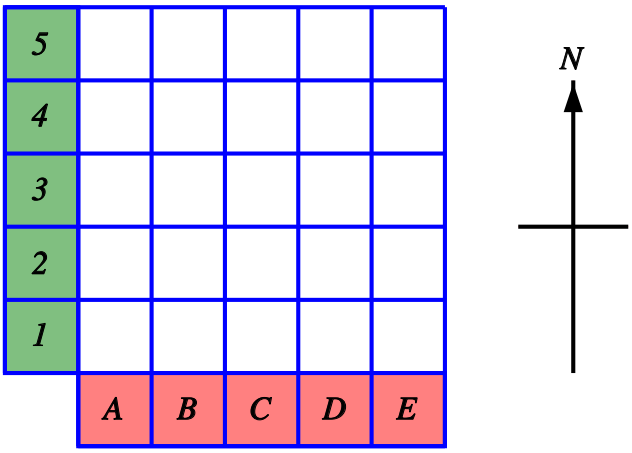

Start at C2 on the grid. Go North 3 squares and then West 2 squares. [1]

Write the position of the square you are now in.

5)

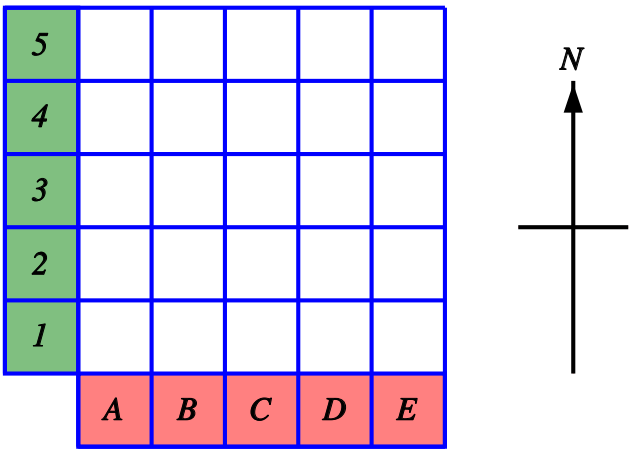

Start at C2 facing North, go forward 2 squares, then turn 90°anticlockwise and go forward 1 square. [1]

Write the position of the square you are now in.

Copyright Mathster.com 2014. Licensed by Your School with permission to redistribute

6)

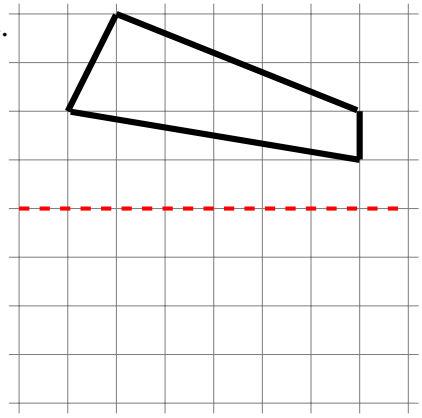

Reflect the shape in the dotted mirror line.

[1]

7)

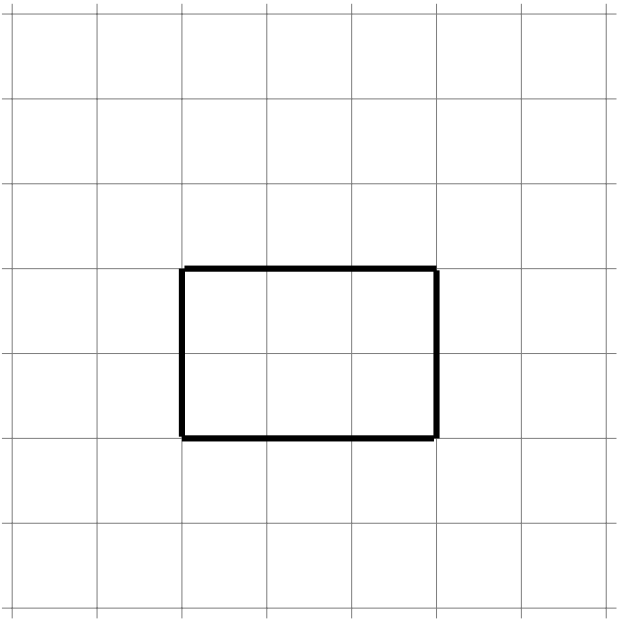

Translate the shape 2 boxes to the left .

[1]

Copyright Mathster.com 2014. Licensed by Your School with permission to redistribute

8)

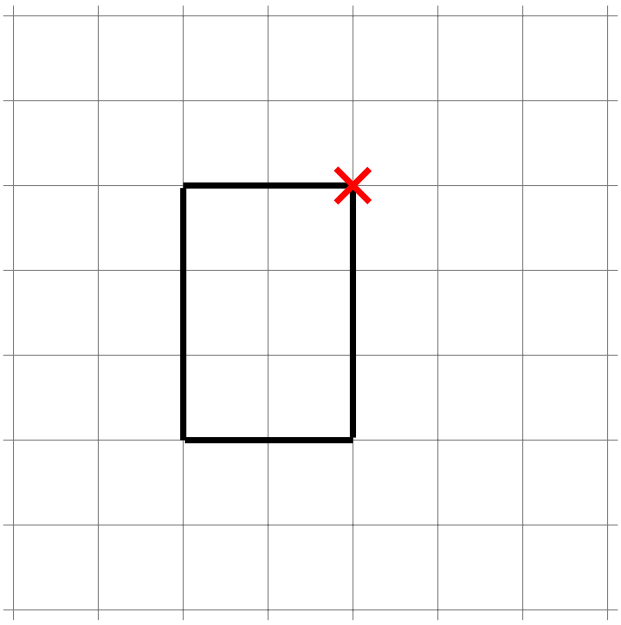

Rotate the shape 90° clockwise about the centre marked with a cross.

[1]

Copyright Mathster.com 2014. Licensed by Your School with permission to redistribute

Solutions for the assessment Turning and movement

1) B and A, F and C, E and G, D and H

2) D

3) 1 D, 2 B, 3 A, 4 C

4) A5

5) B4

6)

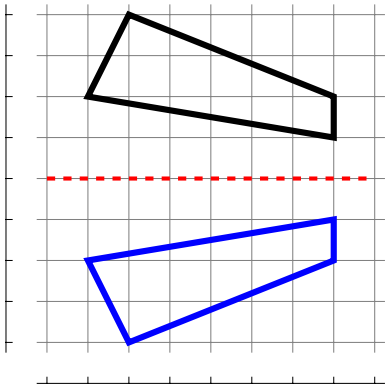

7)

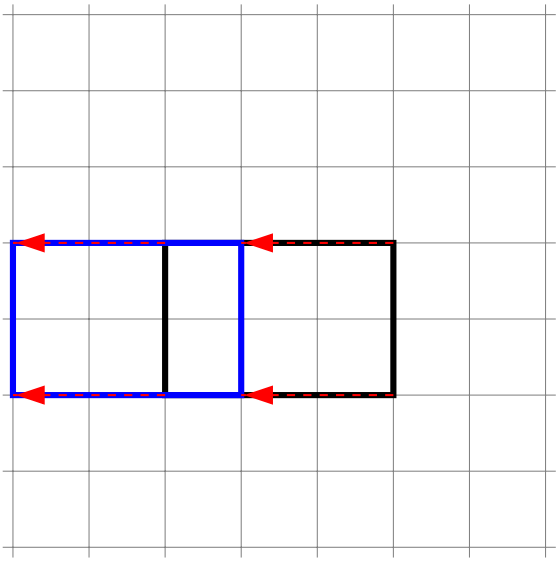

Copyright Mathster.com 2014. Licensed by Your School with permission to redistribute

8)

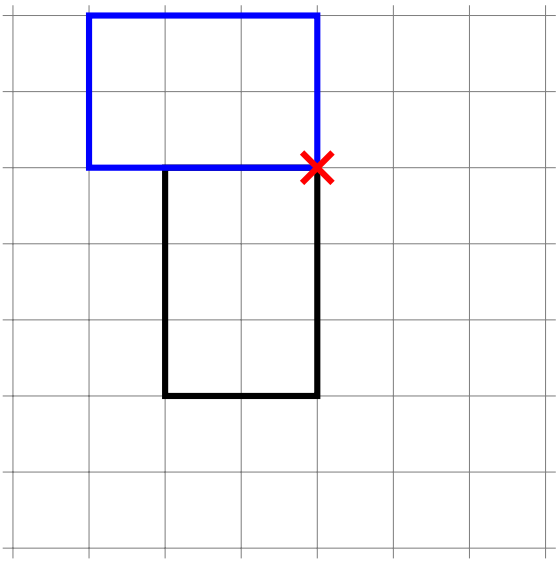

Copyright Mathster.com 2014. Licensed by Your School with permission to redistribute